Name the following countries from their outlines below:

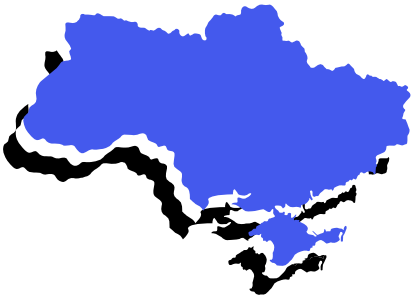

1: _____

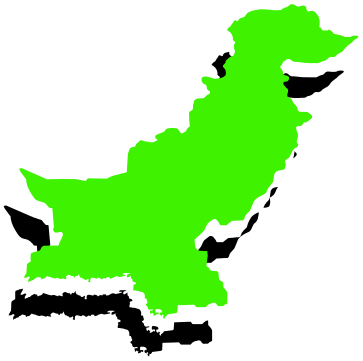

2: _____

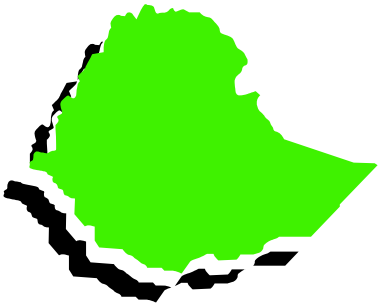

3: _____

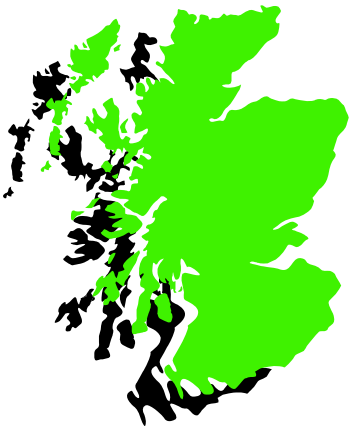

4: _____

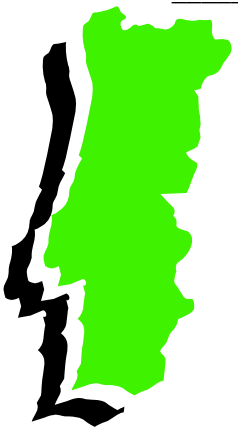

5: _____

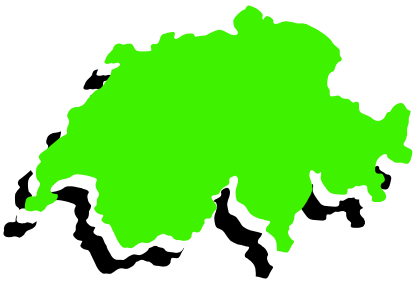

6: _____

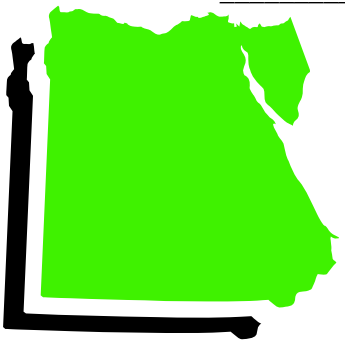

7: _____

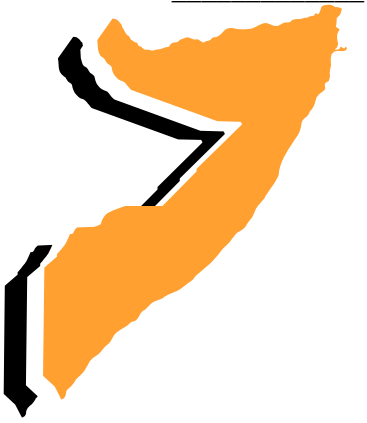

8: _____

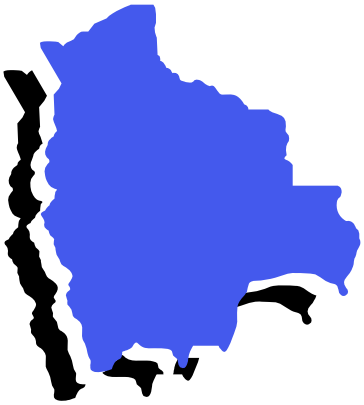

9: _____

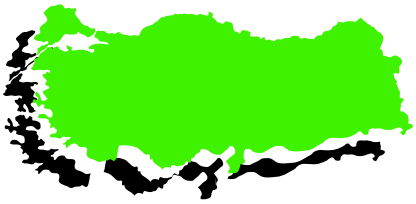

10: _____

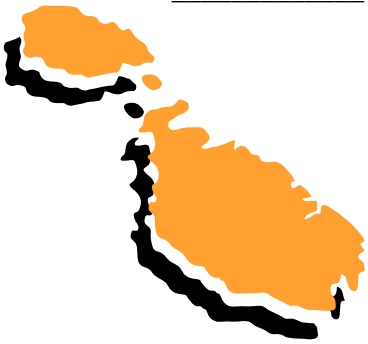

11: _____

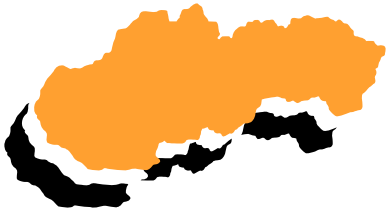

12: _____

And here are the answers:

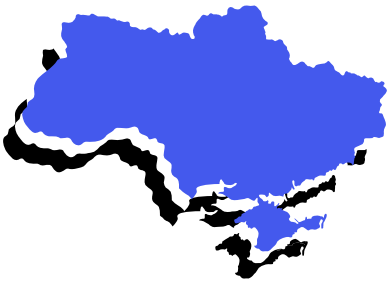

1: Ukraine

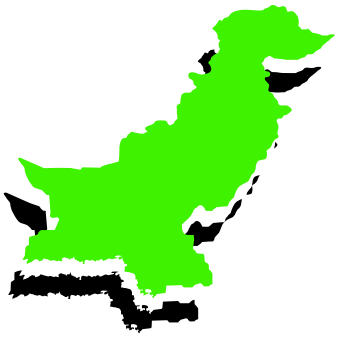

2: Pakistan

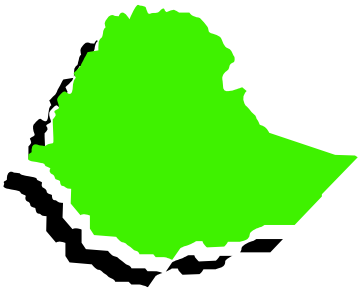

3: Ethiopia

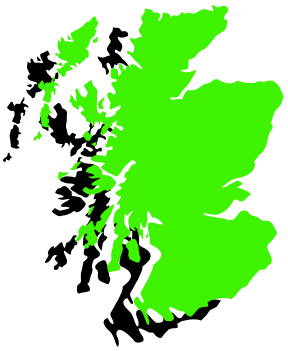

4: Scotland

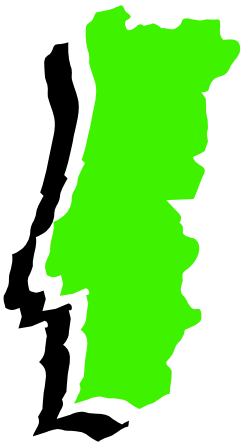

5: Portugal

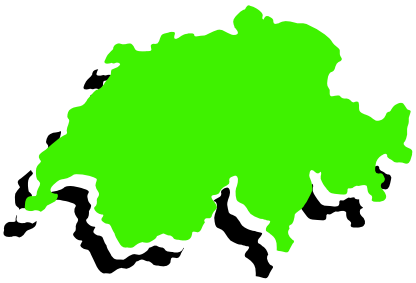

6: Switzerland

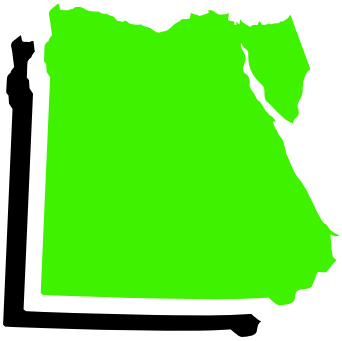

7: Egypt

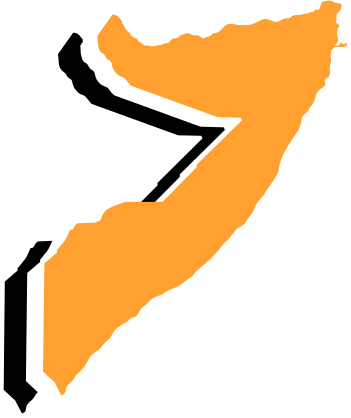

8: Somalia

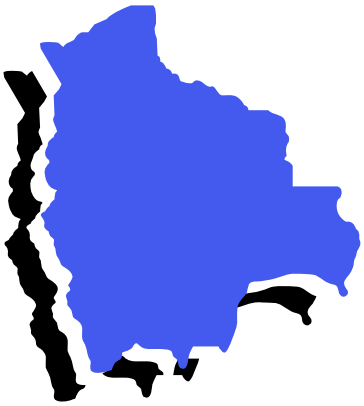

9: Bolivia

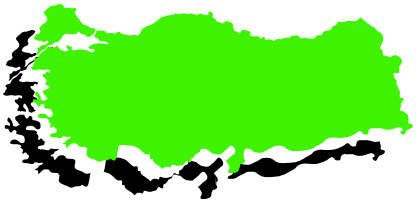

10: Turkey

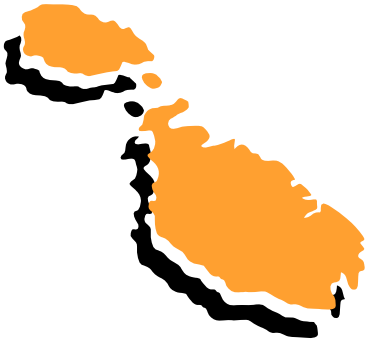

11: Malta

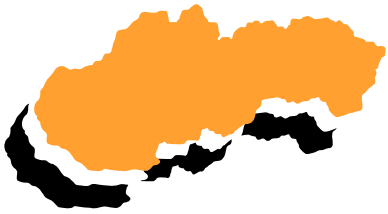

12: Slovakia